Practice Counting Numbers

Write in the missing numbers.

1	2		4	5
6		8	9	
11	12			
16	17		19	
21		23		25
	27			30

© 2007 - 2020 Education.com